Addition – to 10

1 Draw more. How many are there altogether?

3 people Draw 2 more ☐ altogether

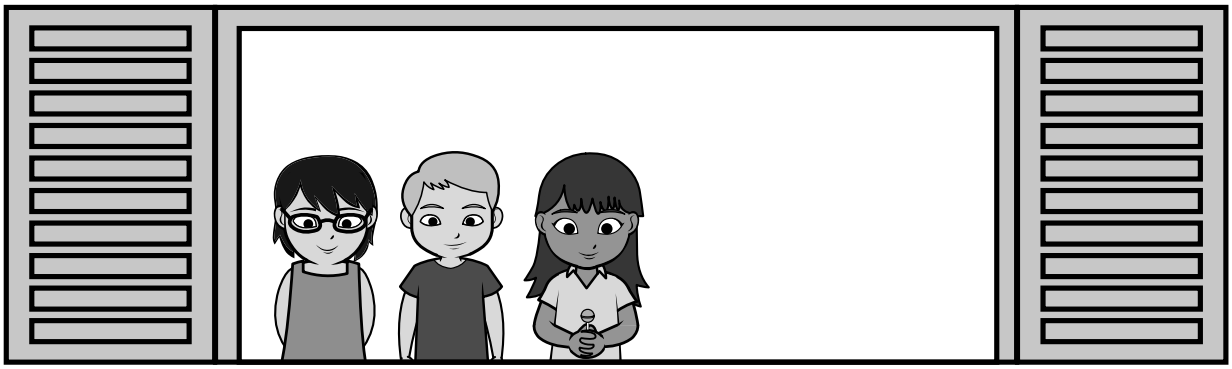

4 cats Draw 3 more ☐ altogether

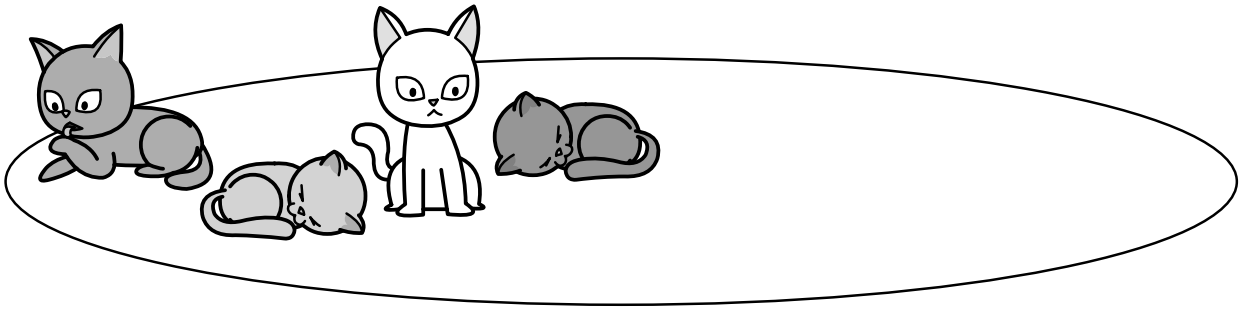

☐ flowers Draw 3 more ☐ altogether

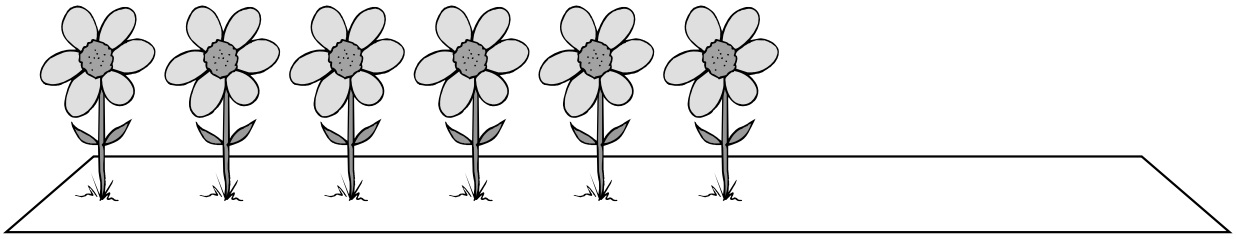

Copyright © 3P Learning

Addition – to 10

1 How many are there altogether?

Say the number fact out loud.

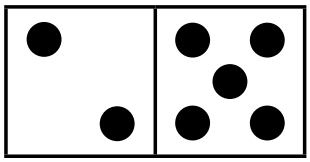

2 and 5 is 7 altogether.

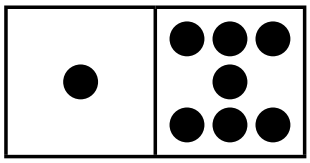

and is altogether.

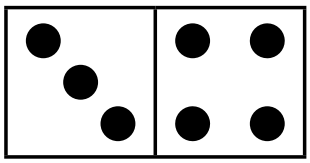

and is altogether.

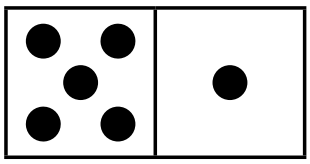

and is altogether.

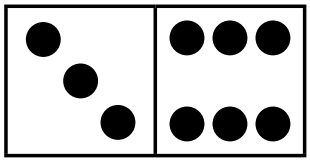

and is altogether.

2

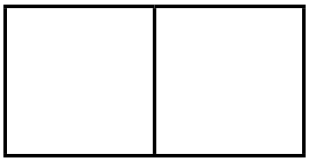

Draw your own dots on the domino.
Finish the number fact.

and is altogether.

Copyright © 3P Learning

Addition – to 10

You will need: scissors glue stick

C copy

What to do:

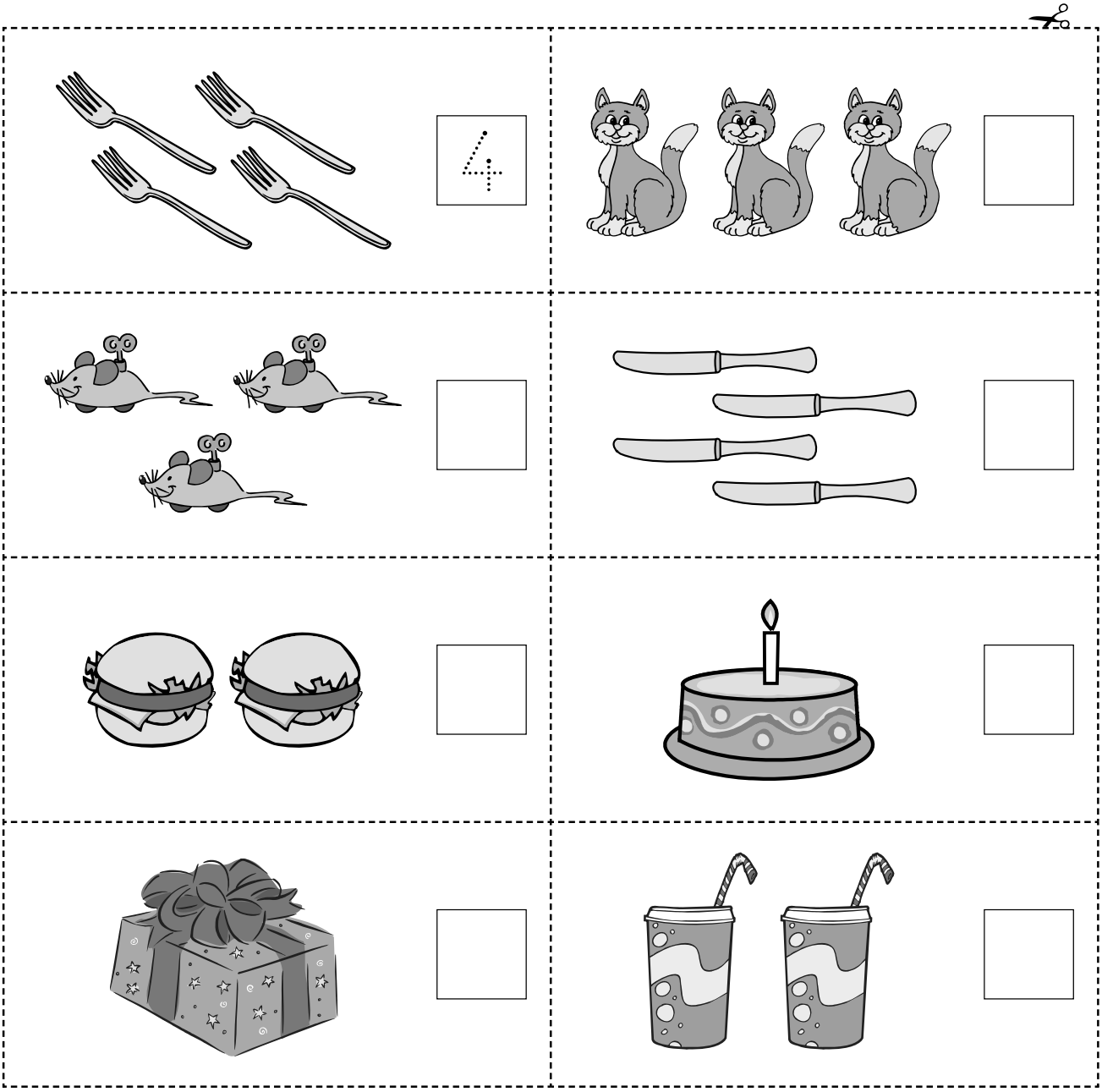

Cut out the boxes. Count and write how many are in each box. Find 2 boxes that match each other. How many things altogether?
Stick them together in your math book.
Record or tell someone the number facts you have made.

Copyright © 3P Learning

Addition – to 10

You will need: a partner scissors

5 blue counters and 5 yellow counters

C copy

What to do:

Player 1, take the blue counters and Player 2, take the yellow counters. Cut out the numbers below.

Turn them face down and spread them out.

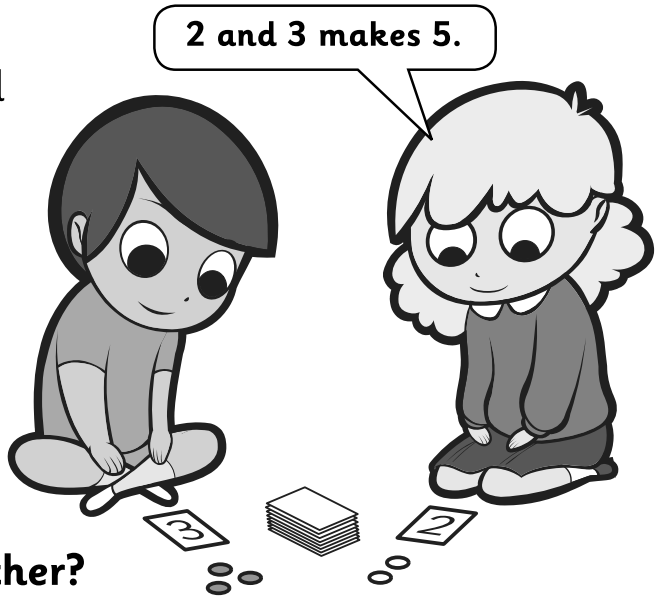

Each player turns over a number and puts out the counters to match it.

How many counters are altogether?

Record your number fact in your math book.

Put the numbers back. Make 5 different sentences.

1	2	3	4	5
1	2	3	4	5

Copyright © 3P Learning

Addition – explore

You will need: a partner counters

What to do:

Work with your partner.

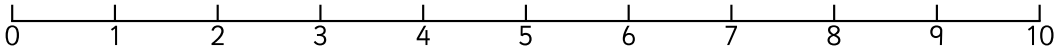

Use pictures, counters or the number line to solve these problems.

5 kids were on the playground.

4 more kids join them.

How many kids are on the playground now? ☐

3 cats were on the mat.

4 more cats sit on the mat.

How many cats are on the mat now? ☐

Help

Copyright © 3P Learning